nombre | curso | fecha

PAUTA ACTIVIDADES: COMPARAR NÚMEROS MENORES A 10 A

1. Marque con una cruz donde hay **más** elementos en cada fila.

a)

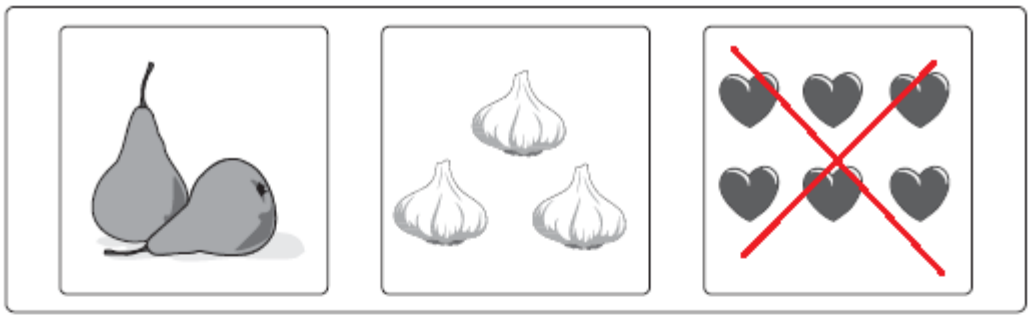

b)

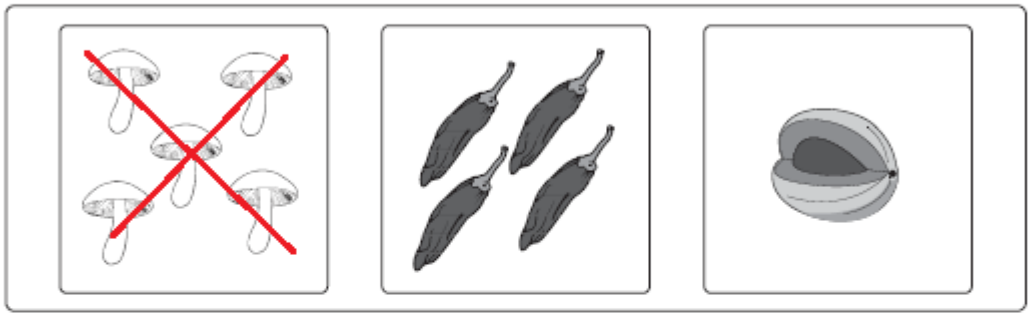

c)

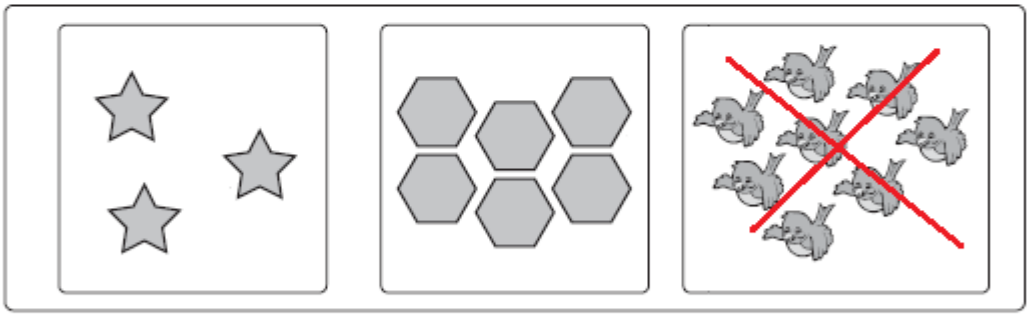

d)

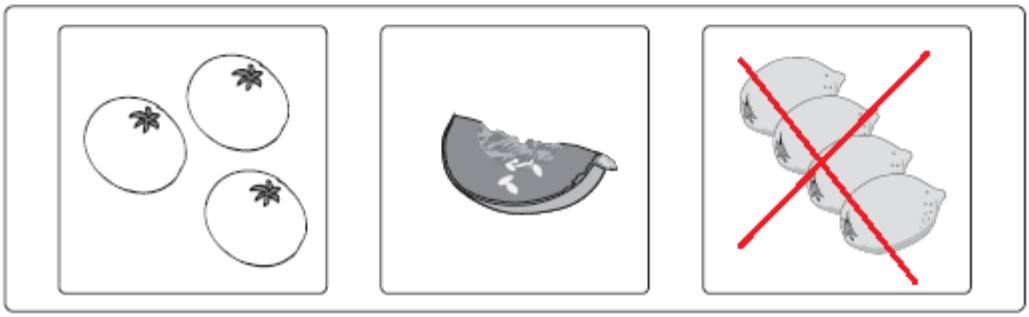

2. Marque con una cruz el número **mayor**, en cada fila:

a) ~~5~~ 2 1 4

b) 3 ~~4~~ 0 1

c) 1 2 ~~5~~ 4

d) 0 1 2 ~~3~~

3. Marque con una cruz donde hay **menos** elementos en cada fila.

a)

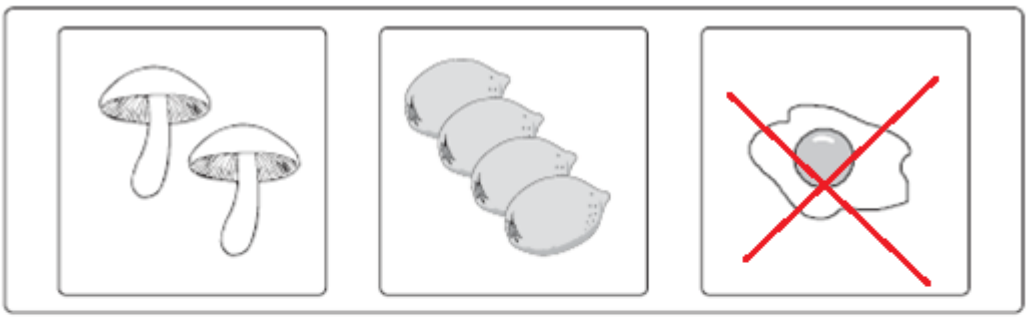

b)

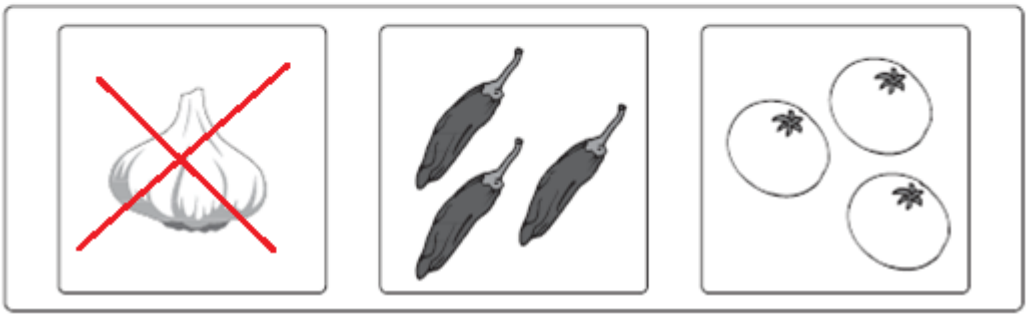

c)

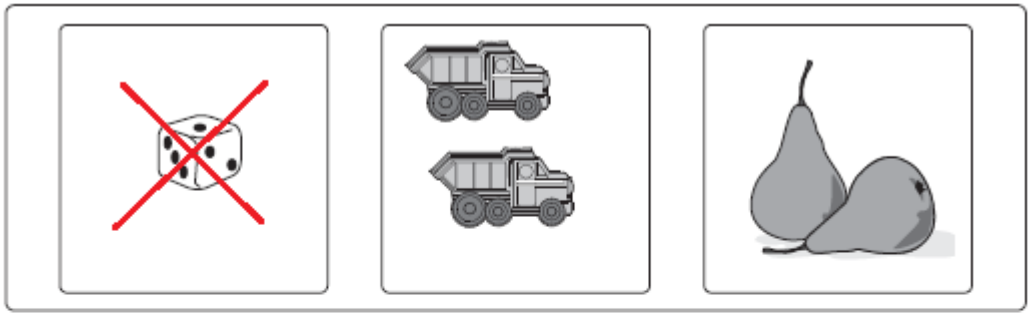

d)

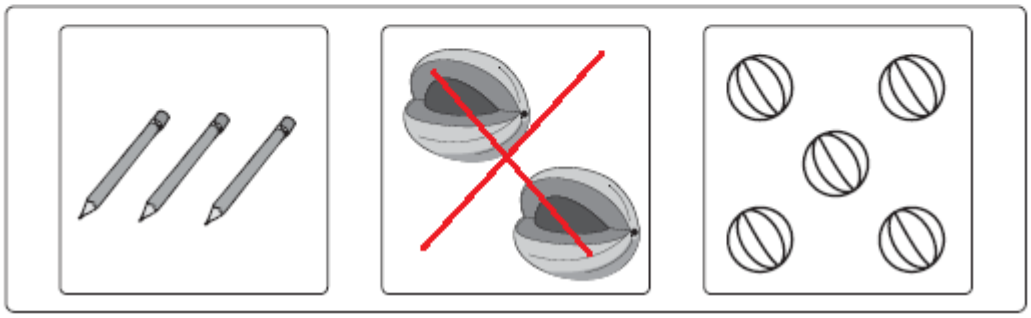

4. Marque con una cruz el número que es **menor**, en cada fila.

a) 5 2 ~~1~~ 4

b) 3 4 ~~0~~ 1

c) ~~1~~ 2 5 4

d) ~~0~~ 1 2 3

FUNDACIÓN AraucaníAprende

Elaborado por: Fundación AraucaníAprende
Modificado por: Ministerio de Educación de Chile